1.

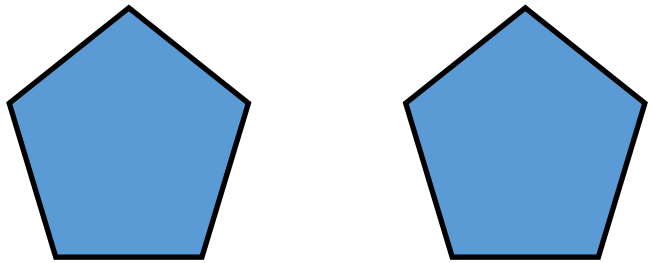

Describe the transformation.

2.

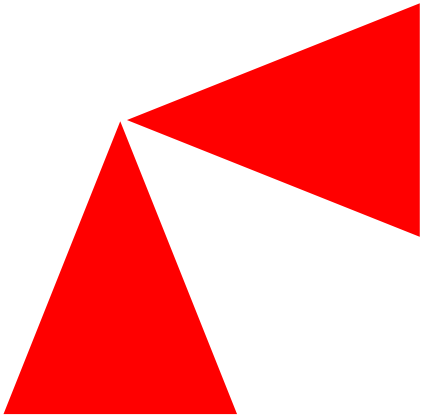

Describe the transformation.

3.

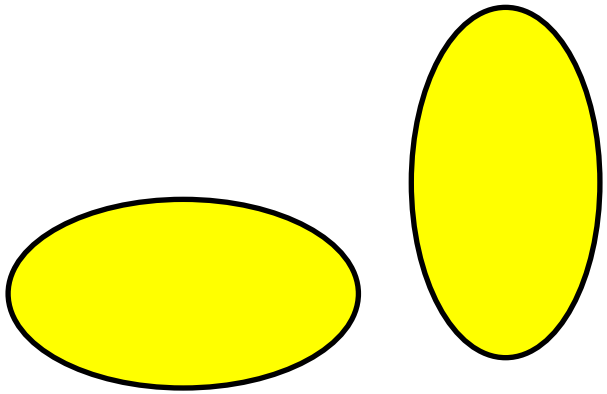

Describe the transformation.

4.

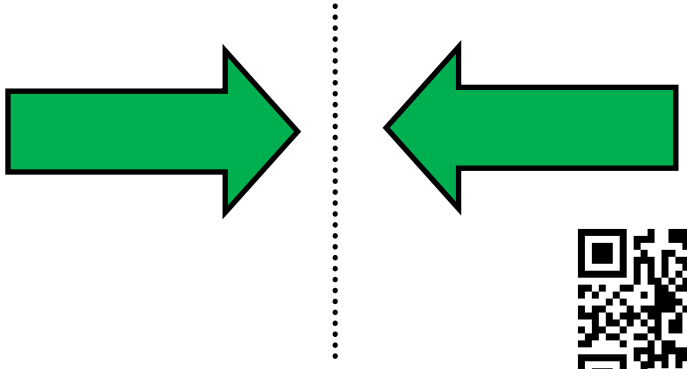

Describe the transformation.

5.

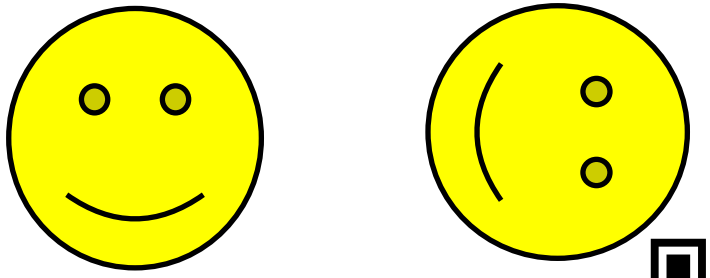

Describe the transformation.

6.

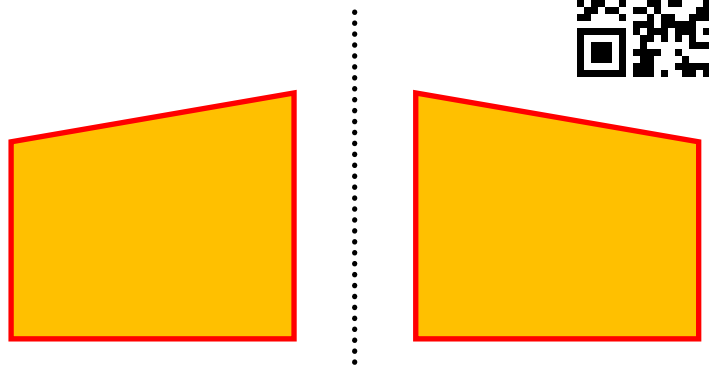

Describe the transformation.

7.

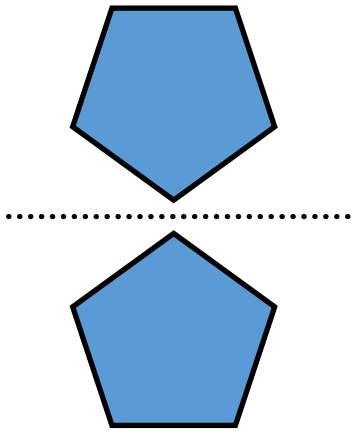

Describe the transformation.

8.

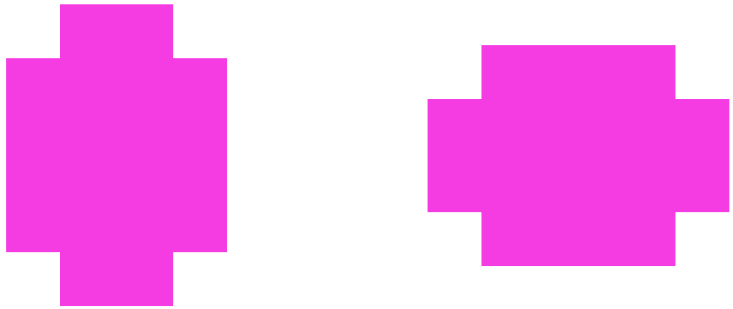

Describe the transformation.

9.

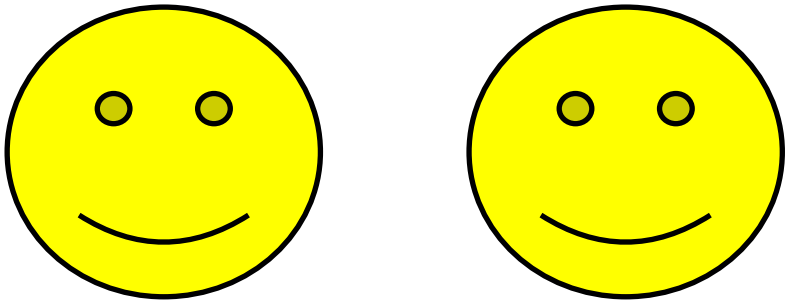

Describe the transformation.

10.

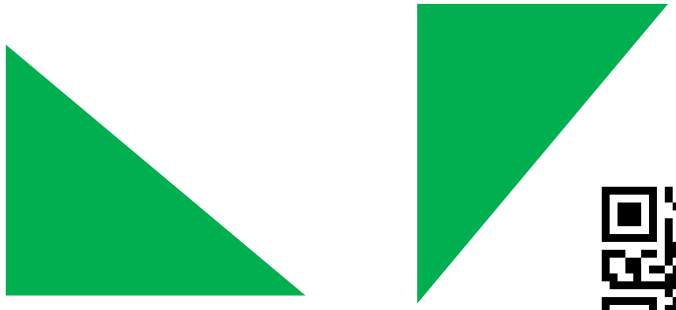

Describe the transformation.

11.

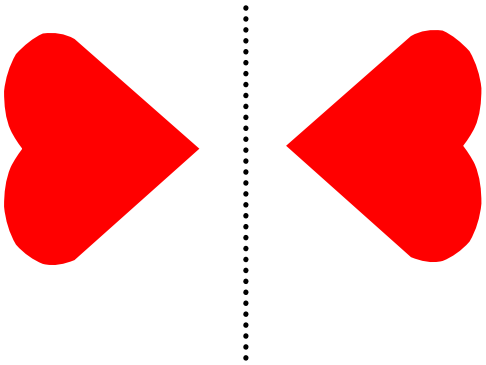

Describe the transformation.

12. Describe the transformation.

13. What is another word for **slide**?

1. Transformation
2. Translation
3. Rotation
4. Reflection

14. What is another word for **flip**?

1. Transformation
2. Translation
3. Rotation
4. Reflection

15. What is another word for **turn**?

1. Transformation
2. Translation
3. Rotation
4. Reflection

16.

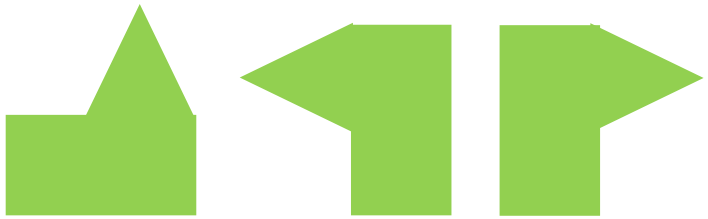

What are the transformations in order?

Name: _____

1. _____
2. _____
3. _____
4. _____
5. _____
6. _____
7. _____
8. _____
9. _____
10. _____
11. _____
12. _____
13. _____
14. _____
15. _____
16. _____

Name: _____

1. _____
2. _____
3. _____
4. _____
5. _____
6. _____
7. _____
8. _____
9. _____
10. _____
11. _____
12. _____
13. _____
14. _____
15. _____
16. _____